Unit 1

# Free Time

## Lesson 1 Learn

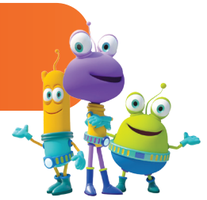

### A Look and match.

1 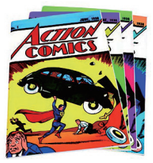

2 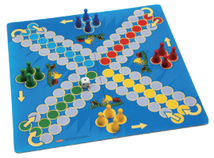

3 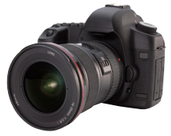

4 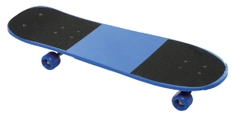

5 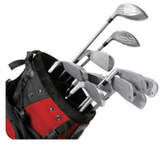

6 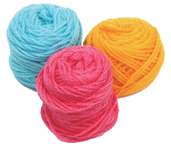

- a camera
- a skateboard
- a board game
- yarn
- comic books
- golf clubs

### B Look and write.

drone | beads | skateboard
yarn | scooter | camera

**Down ⬇**

1 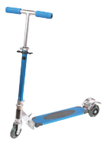

3 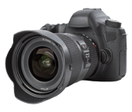

5 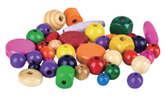

**Across ➡**

2 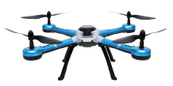

4 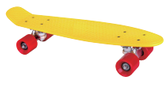

6 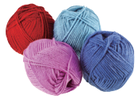

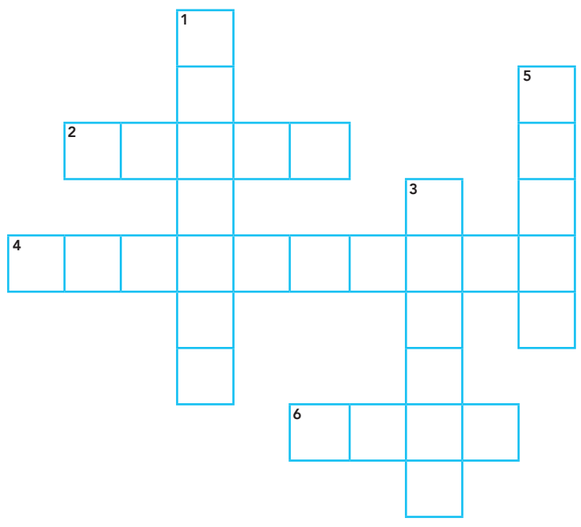



### C Look, read, and match.

1 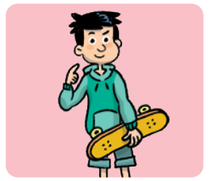

2 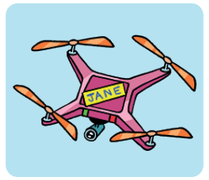


3 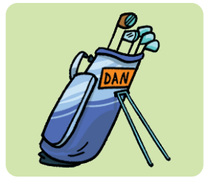


- It's Jane's drone.
- It's mine.
- They're Dan's golf clubs.
- It's hers.
- It's my skateboard.
- They're his.

### D Look, read, and write.

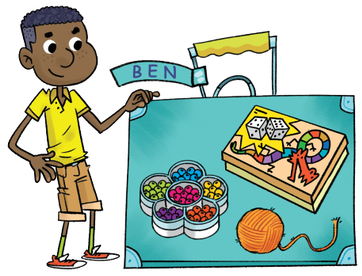


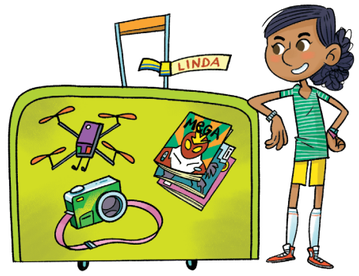


1 Whose comic books are these? 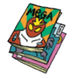

They're Linda's comic books. They're hers.

2 Whose camera is this? 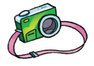

It's . .

3 Whose beads are these? 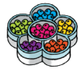

. .

# Lesson 2 Learn More

## A Look and circle.

1 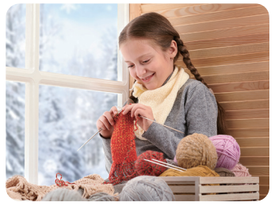

fly a drone

knit scarves

2 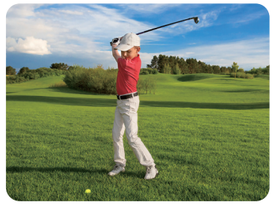

play golf

bake cookies

3 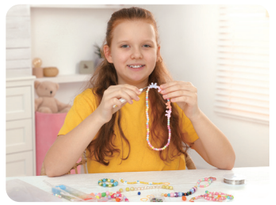

make jewelry

ride a scooter

4 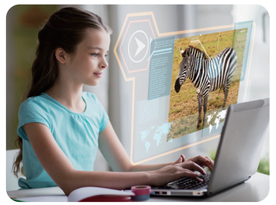

skateboard

surf the internet

5 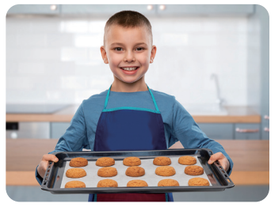

bake cookies

play golf

6 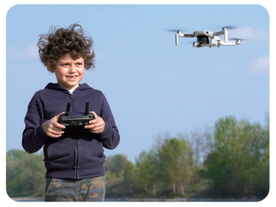

make jewelry

fly a drone

7 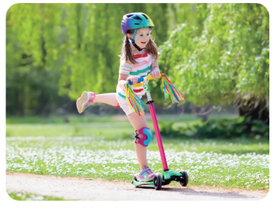

ride a scooter

knit scarves

8 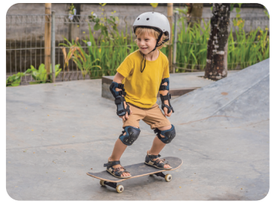

surf the internet

skateboard

## B Write the words with *-ing*.

1 knit ➡ _____ scarves

2 bake ➡ _____ cookies

3 ride ➡ _____ a scooter

4 surf ➡ _____ the internet

5 fly ➡ _____ a drone

6 make ➡ _____ jewelry

7 play ➡ _____ golf

8 skateboard ➡ _____



## C Look and write.

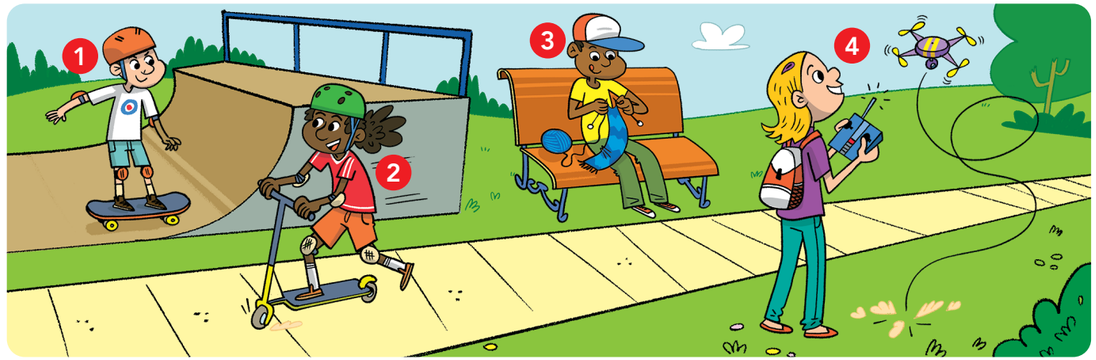


1 He likes skateboarding.

2 She likes _____ a scooter.

3 He likes _____ scarves.

4 She likes _____ a drone.

## D Look, read, and write.

1 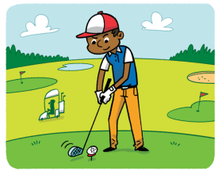

What does he like doing in his free time?

He likes playing golf.

2 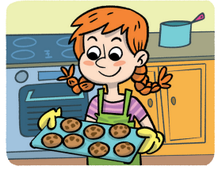

What does she like doing in her free time?

She likes _____.

3 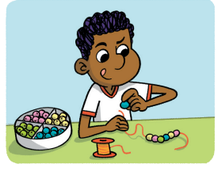

What does he like doing in his free time?

_____

4 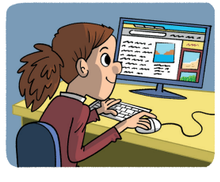

What does she like doing in her free time?

_____

# Lesson 3 Story

## A Read and write the numbers.

Team Uniforms

1 I like baking cookies.
2 What do you like doing in your free time?
3 They're Bear's beads.
4 Whose beads are these?

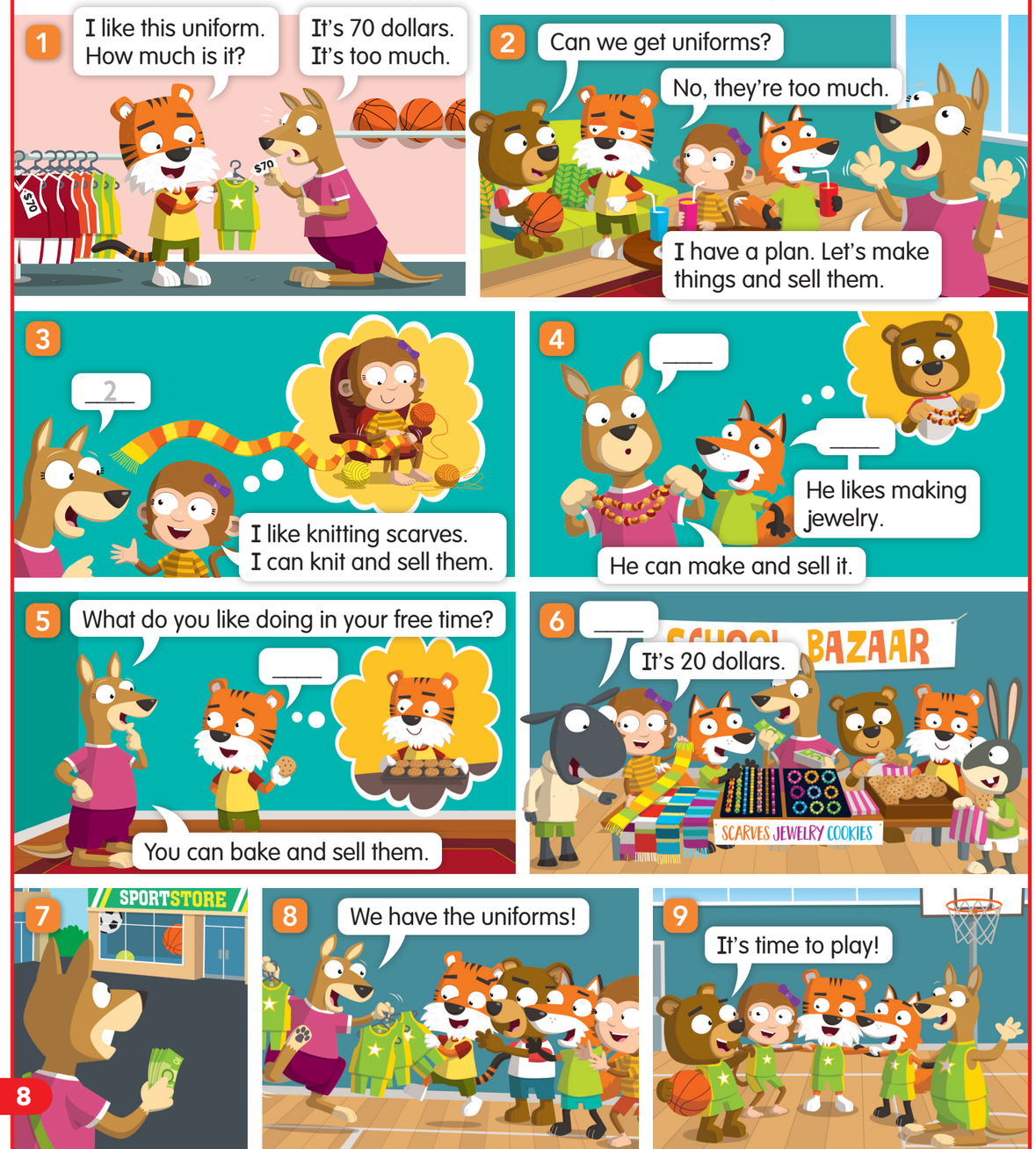

5 How much is it?

## B Read and circle.

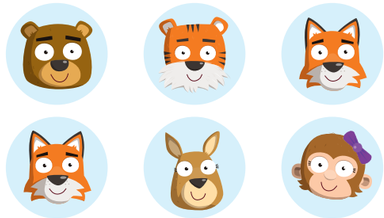

1 He likes making jewelry in his free time.

2 She likes knitting scarves in her free time.

## C Read, circle, and write.

1

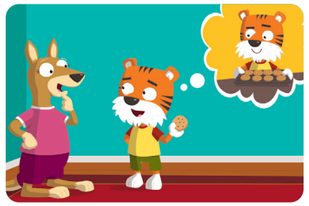

What do / does Tiger like do / doing in his free time?

He likes _____.

2

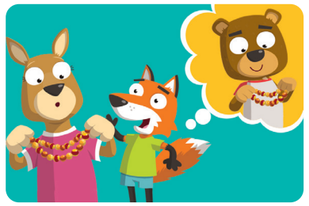

Whose beads are this / these ?

_____

## Daily English!

## D Look and write.

1

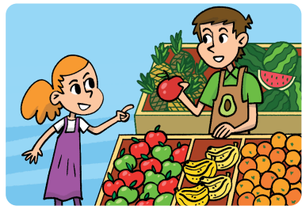

How much is it?

It's 2 dollars.

2

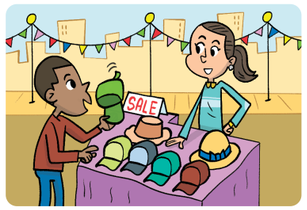


How _____?

_____ 20 _____.

Lesson 4 CLIL Math

## A Read and fill in the blanks.

bar graph voted compare information

# Which FREE TIME ACTIVITY Do You Like?

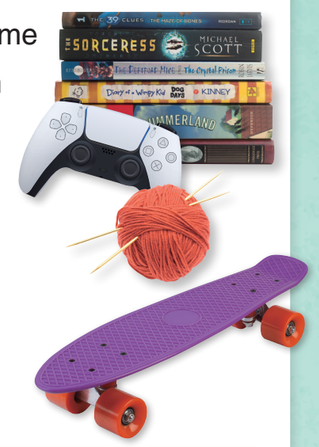

Brian and his class _____ for their favorite free time activity. Six children voted for skateboarding, eight children voted for playing video games, and four children voted for reading books. Only two children voted for knitting things.

Can they show this data in an easy and simple way?
A _____ will help them because it shows _____ in a picture.

First, they can make a chart to record data as below.

| Favorite Free Time Activity | | | | |
|---|---|---|---|---|
| Activity | skateboarding | playing video games | reading books | knitting |
| No. of Children | 6 | 8 | 4 | 2 |

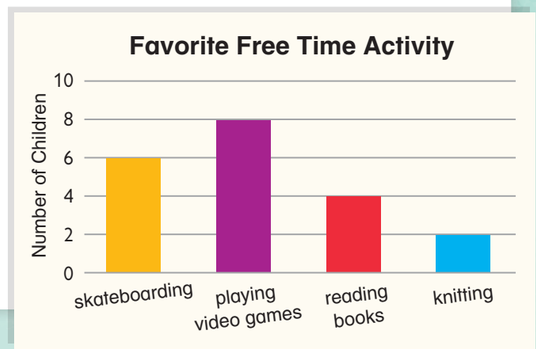

Then they can show the data from the chart using a _____ graph. Look at the graph. It has the kinds of free time activities on the bottom and the number of children on the left side. Each bar tells how many children like that activity. Bar graphs help to _____ data. This graph shows that most children like playing video games in their free time.

## B Read and check ✓ True or False.

| | True | False |
|---|---|---|
| 1 A graph shows information in a picture. | ☐ | ☐ |
| 2 A graph is a difficult way to show data. | ☐ | ☐ |
| 3 Bar graphs use the same heights of bars. | ☐ | ☐ |
| 4 Bar graphs help to compare data using bars. | ☐ | ☐ |

## C Look, read, and circle.

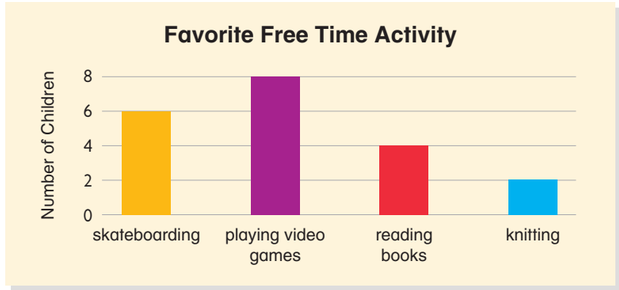


1 This is a _____ of Brian's class' favorite free time activities.
a chart b pie graph c bar graph

2 It has the kinds of free time activities on the _____.
a left side b right side c bottom

3 Six children voted for _____.
a reading books b skateboarding c knitting

4 _____ more children like reading books than knitting.
a Two b Four c Six

5 Most children like _____ in their free time.
a playing video games b reading books c skateboarding